NAME THAT POLYGON!

In the boxes below, write the name of each polygon.

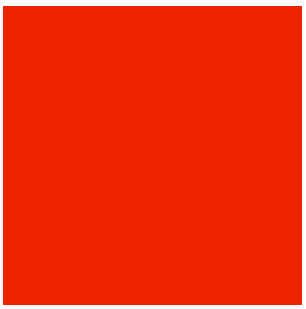

Four sides

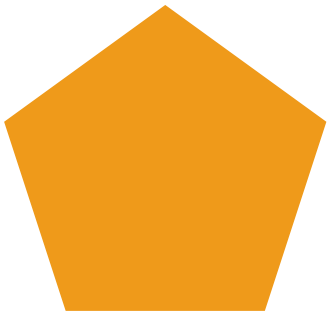

Five sides

Six sides

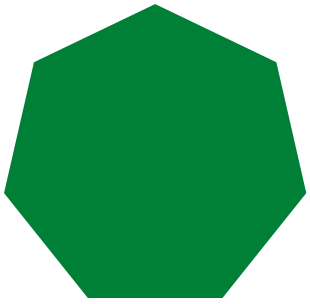

Seven sides

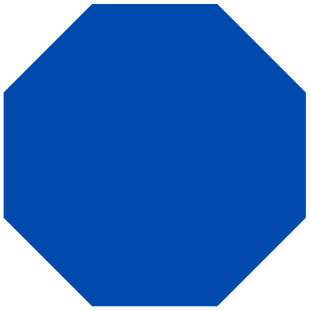

Eight sides

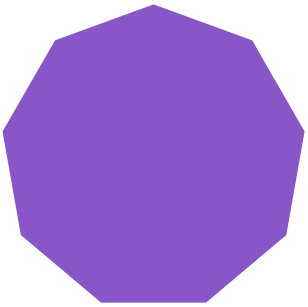

Nine sides

HOW MANY SIDES?

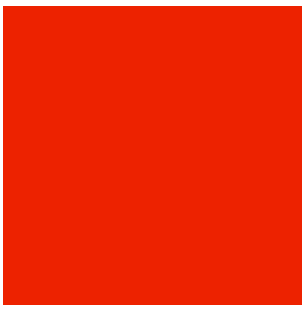

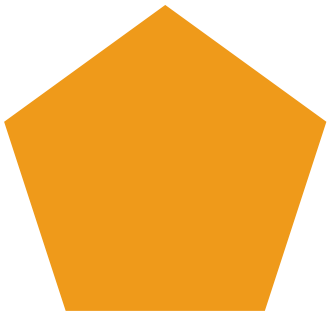

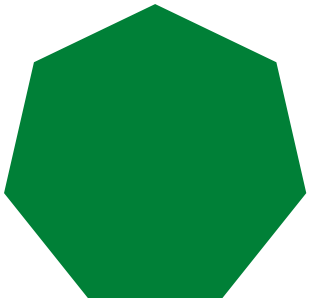

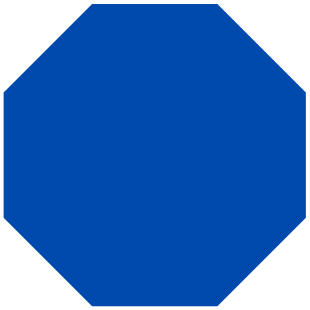

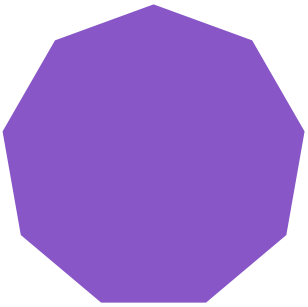

In the boxes below, write the number of sides for each shape.